NORTH-EX PUBLIC SCHOOL (Session 2020-21)

Class – 2nd

Subject - Maths

Unit/Chapter - 2

Topic – Addition

Worksheet No - 5

*Note- Before attempting the question and answers you must check the link given below which will help you understand the chapter thoroughly.

You can download the assignment or if you do not have the facility to get printout then you can ask your ward to copy the assignment in a simple notebook and must do question and answers in the notebook.

Link- https://youtu.be/IEDfnGK2fik

NOTES:

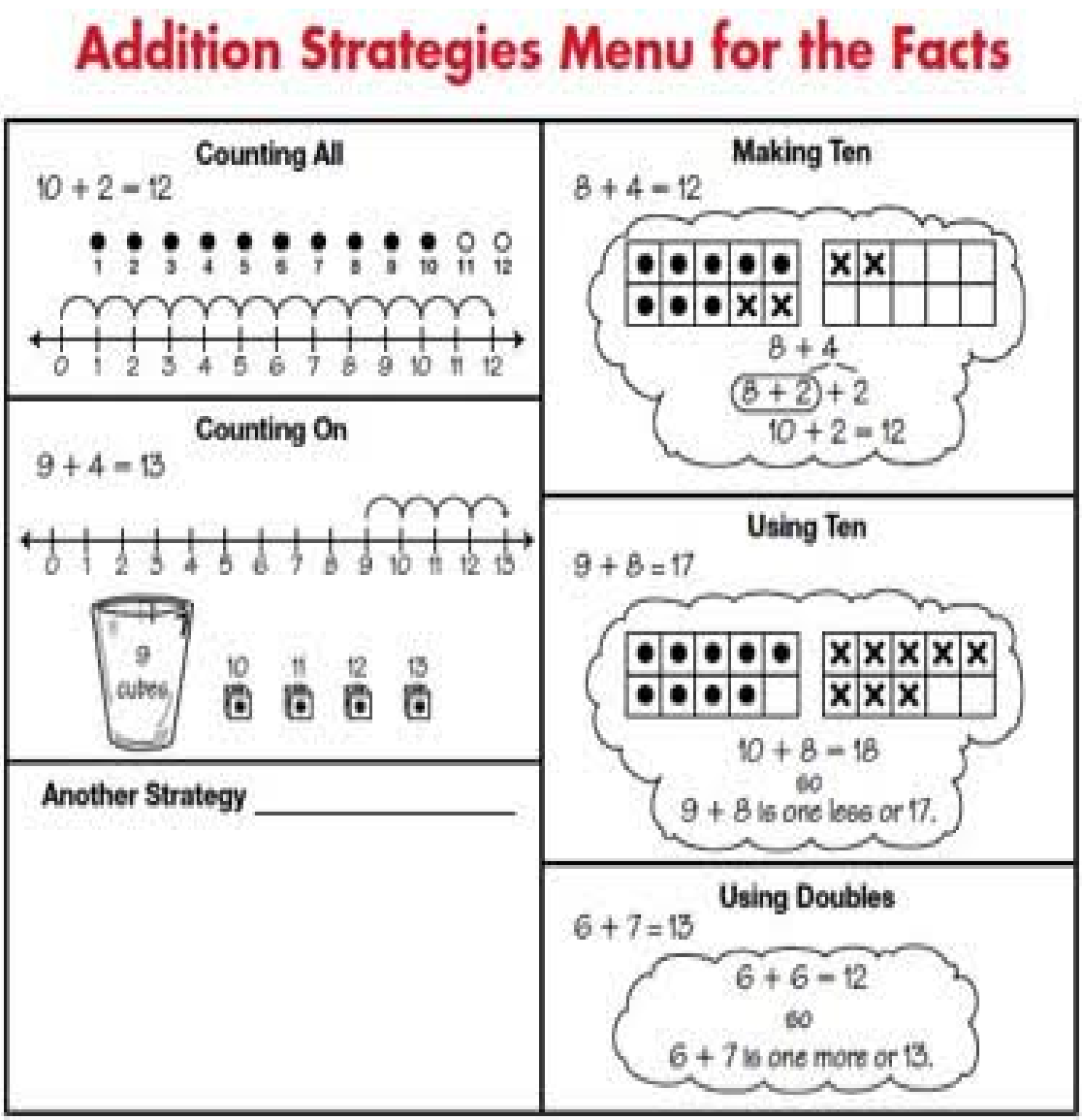

Remember

When you add zero to a number, the sum is the number itself.

9 + 0 = 9

10 + 0 = _____

When you add 1 to a number, the sum is the next number.

6 + 1 = 7

10 + 1 = _____

Numbers can be added in any order. Their sum will remain the same.

2 + 3 = 5

3 + 2 = _____

ADDING THREE 2-DIGIT NUMBERS

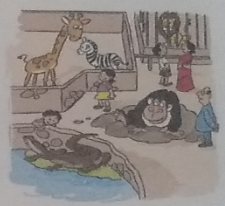

On Tuesday 23 children, 15 women and 10 men visited the zoo. How many people visited the zoo on Tuesday?

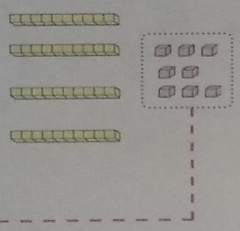

STEP 1 Add the **ones**.

	T	O
	2	3
	1	5
+	1	0
		8

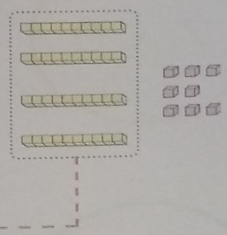

STEP 2 Add the **tens**.

	T	O
	2	3
	1	5
+	1	0
	4	8

48 people visited the zoo on Tuesday.

Colour get al sums

Worksheet

Q-1. Find the sum

	5	1		1	2		2	3		7	6
		7		2	0		1	4		1	0
+	2	0	+	1	6	+	1	1	+	1	1
	6	1		3	0		2	8		4	5
	3	0		3	6		3	1		2	1
+		8	+	2	2	+	4	0	+	3	3

B. How many?

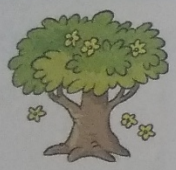

Nikita planted 12 trees. Jose planted 22 trees. Salma planted 31 trees. How many trees did they plant in all?

	T	O
+		

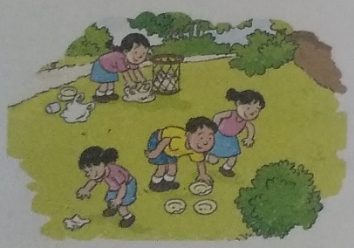

These children decided to clean the park before playing. Harpreet picked up 62 pieces of paper. Udai picked up 21 pieces and Leena picked up 16 pieces. How many pieces did they pick up in all?

	T	O
+		

Make a ten.

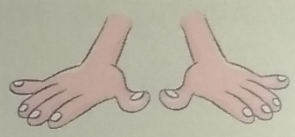

1 + 9 = _____

9 + _____ = 10

2 + 8 = _____

_____ + 2 = 10

3 + 7 = _____

_____ + 7 = 10

4 + 6 = _____

6 + _____ = 10

5 + 5 = _____

5 + _____ = 10

Answers: [redacted]

1. Find the sum

51	12	23	76
7	20	14	10
+ 20	+ 16	+ 11	+ 11
78	48	48	97
61	30	28	45
30	36	31	21
+ 8	+ 22	+ 40	+ 33
99	88	99	99

2. How many ?

1.

T	O
1	2
2	2
+ 3	1
6	5

2.

T	O
6	2
2	1
+ 1	6
9	9

3. Make a ten

1 + 9 = 10

9 + 1 = 10

2 + 8 = 10

8 + 2 = 10

3 + 7 = 10

3 + 7 = 10

4 + 6 = 10

6 + 4 = 10

5 + 5 = 10

5 + 5 = 10